Y3 – Spring – Block 4 – Step 8 – Measure capacity and volume in litres and millilitres Answers

Question	Answer
1	a) 600 ml b) 2 l and 600 ml c) 1 l and 900 ml d) 3 l and 200 ml
2	a) 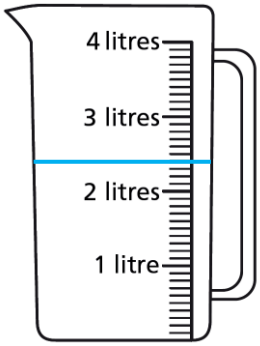 b) 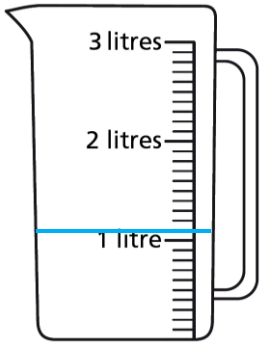 c) 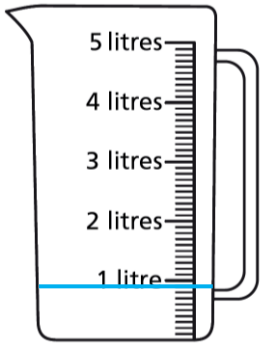
3	a) 400 ml b) 2 l and 400 ml c) 4 l and 800 ml d) 3 l and 250 ml Divide 1,000 by the number of intervals in 1 litre.

Y3 – Summer – Block 4 – Step 8 – Measure capacity and volume in litres and millilitres Answers (continued)

Question	Answer
4	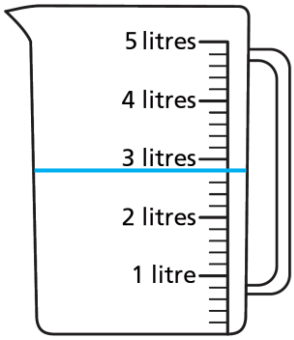 The level is lower, because the jug is wider.
5	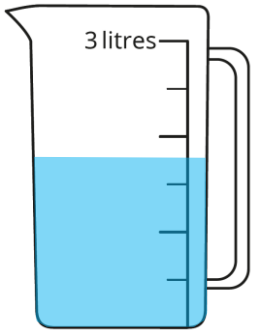